BACCALAURÉAT - Session 2015

Epreuve de Discipline Non Linguistique

Mathématiques/Anglais

Alice ran after a rabbit with a watch

Alice ran after a rabbit with a watch [...] and fortunately was just in time to see it pop down a large rabbit-hole under the hedge.
In another moment down went Alice after it [...].
The rabbit-hole went straight on like a tunnel for some way, and then dipped suddenly down, so suddenly that Alice had not a moment to think about stopping herself before she found herself falling down a very deep well.
[...] Down, down, down. Would the fall never come to an end ! 'I wonder how many miles I've fallen by this time ?' she said aloud. 'I must be getting somewhere near the centre of the earth. Let me see : that would be four thousand miles down, I think—' [...] 'I wonder if I shall fall right through the earth ! How funny it'll seem to come out among the people that walk with their heads downward !

Alice's Adventures in Wonderland, 1865, by Lewis Carroll.

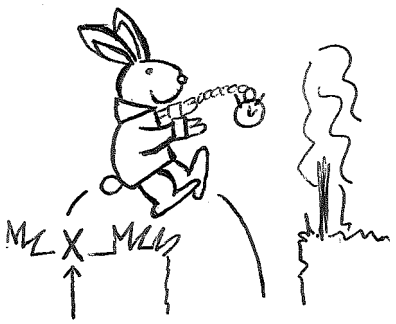

1.a. Make a short presentation of the text.
1.b. Give the radius of the Earth R_{Earth} in miles.
Do you know how many kilometers it is ?

2.

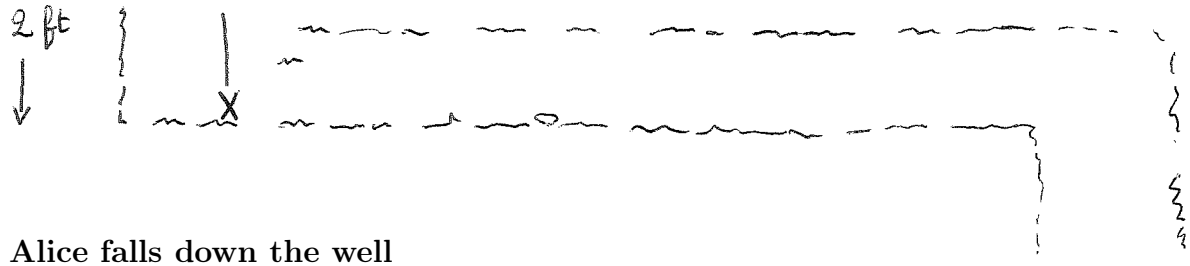

The Rabbit pops down a large rabbit-hole
Let's say that the altitude of this strange Rabbit during its spring[1] (in feet) is given by the function f : $f(t) = -t^2 + 0.5t + 2$ for $t \in [0; 10]$ (t is the time in second).
2.a. What kind of function is f ?
2.b. At time $t = 0$, the Rabbit starts its spring at 2 feet high.
So $f(0) = 2$.
When will it land on the ground of the rabbit-hole (at 0 foot high) ?

1 : un saut

3. Alice falls down the well
Near the surface of the Earth, the gravity of Earth is equal to $g = 9.8\ m/s^2$.
But as Alice is falling deep down, we consider that the gravity (in m/s^2) is equal to $h(r) = g\dfrac{r}{R_{Earth}} = 1.5 \times 10^{-6} \times r$
where r is the distance between Alice and the center of the Earth (in meters).
3.a. What kind of function is h ?
3.b.

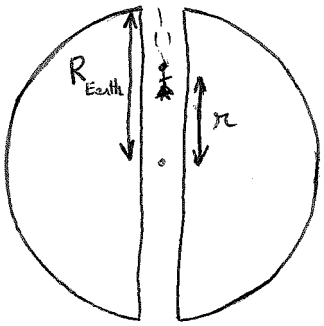

Sketch the graph of the function h for $r \in [0; 6.4 \times 10^6]$.

4. Assuming the Earth to be of uniform density and neglecting air friction and high temperature of her trip, Alice would pop up on the opposite side of the Earth after a little more than 42 minutes... What an amazing trip, don't you think ?